Chemistry 2302 Tuesday, June 24

Workshop 5
Aromatic Ions in Acid-Base Reactions

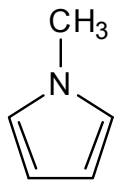

For each of the pairs of bases below,

- Draw the conjugate acid in the box; and
- Predict which will be the stronger base.

+ HA ⇌ + A^-

which is the stronger base? (circle one)

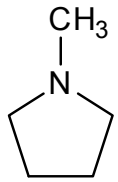

+ HA ⇌ + A^-

(continued on next page)

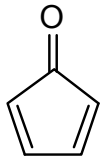

+ HA ⇌ + A^-

which is the stronger base? (circle one)

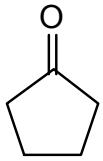

+ HA ⇌ + A^-

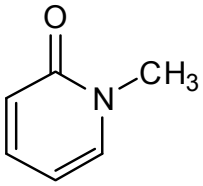

+ HA ⇌ + A^-

which is the stronger base? (circle one)

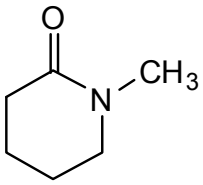

+ HA ⇌ + A^-